Name: _____ Date: _____

Answer the following question

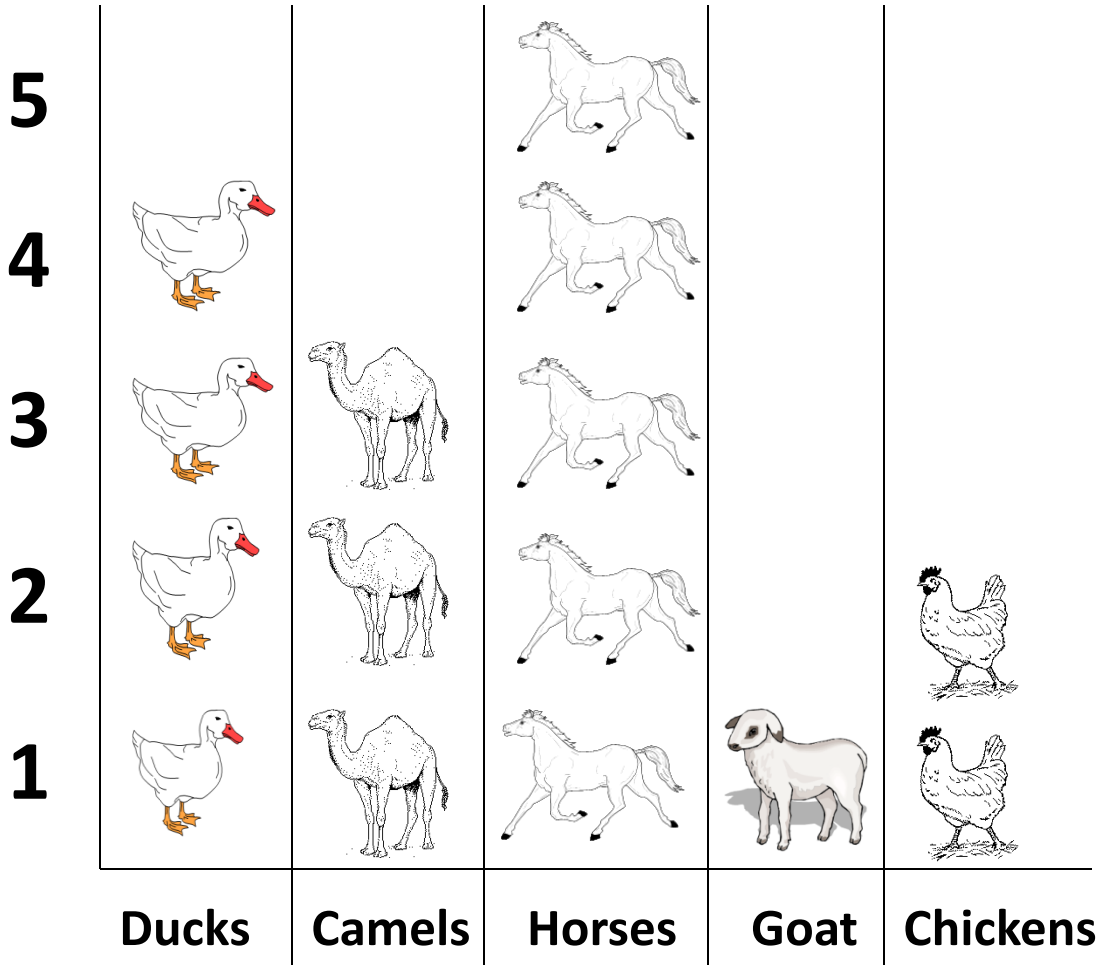

How many 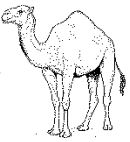 ? _____

How many 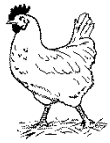 ? _____

How many 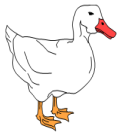 ? _____

Which has more ? _____

Which has less ? _____